Add 2 or more fractions

1 Complete the additions.

a) 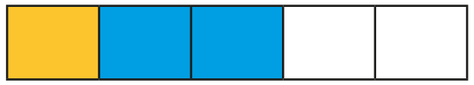

$\frac{1}{5} + \frac{2}{5} = \square$

b) 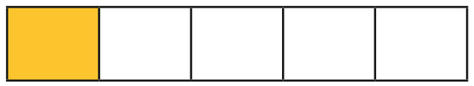

$\frac{1}{5} + \frac{3}{5} = \square$

c) 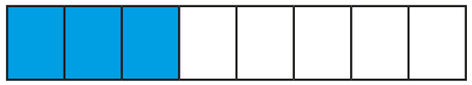

$\frac{3}{8} + \frac{3}{8} = \square$

d) 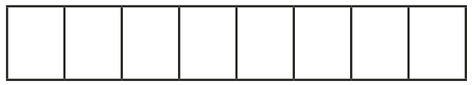

$\frac{3}{8} + \frac{1}{8} = \square$

2 Complete the part-whole models.

a)

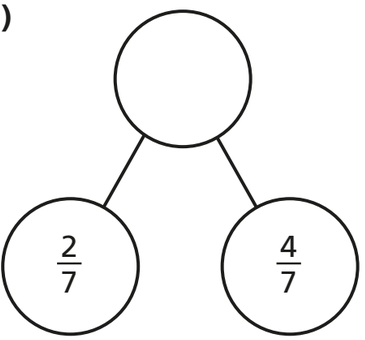

b)

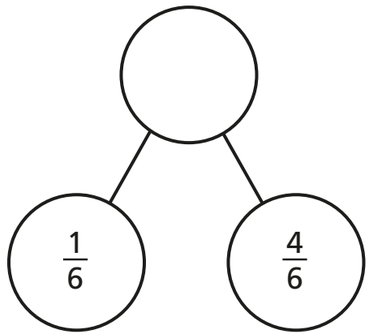

c)

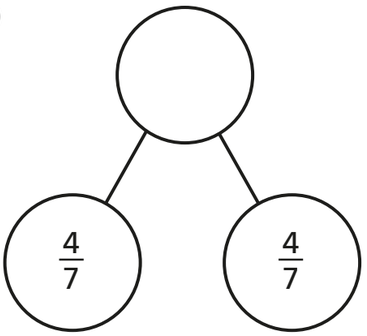

d) Which part-whole model is the odd one out?

Explain your choice to a partner.

Did you both have the same answer?

3 Complete the additions.

a) $\frac{3}{7} + \frac{3}{7} = \square$

b) $\frac{3}{7} + \frac{4}{7} = \square = \square$

c) $\frac{4}{5} + \frac{3}{5} = \square = \square$

d) $\frac{8}{5} + \frac{6}{5} = \square = \square$

e) $\frac{8}{11} + \frac{6}{11} = \square = \square$

f) $\frac{4}{11} + \frac{4}{11} + \frac{6}{11} = \square = \square$

g) $\frac{3}{11} + \frac{3}{11} + \frac{8}{11} = \square = \square$

h) $\frac{3}{7} + \frac{3}{7} + \frac{8}{7} = \square = \square$

© White Rose Maths 2019

4

$$\frac{\square}{4} + \frac{\square}{4} = \frac{9}{4}$$

What could the missing numerators be?

Give four different possibilities.

$$\frac{\square}{4} + \frac{\square}{4} = \frac{9}{4} \qquad \frac{\square}{4} + \frac{\square}{4} = \frac{9}{4}$$

$$\frac{\square}{4} + \frac{\square}{4} = \frac{9}{4} \qquad \frac{\square}{4} + \frac{\square}{4} = \frac{9}{4}$$

5

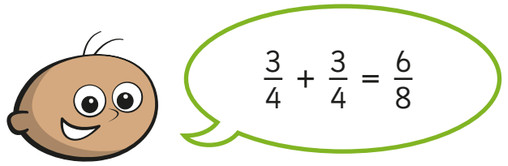

Tommy is adding fractions.

Explain why Tommy is incorrect.

6 Complete the number sentences.

a) $\frac{3}{8} + \frac{\square}{8} = \frac{7}{8}$

b) $\frac{3}{8} + \frac{\square}{8} = 1$

c) $\frac{3}{16} + \frac{\square}{\square} = 1$

d) $\frac{4}{9} + \frac{\square}{9} = \frac{11}{9} = 1\frac{\square}{9}$

e) $\frac{4}{9} + \frac{\square}{9} = \frac{13}{9} = 1\frac{\square}{9}$

f) $\frac{4}{9} + \frac{\square}{9} = \frac{\square}{9} = 1\frac{7}{9}$

g) $\frac{5}{7} + \frac{\square}{7} + \frac{5}{7} = 2$

h) $\frac{5}{7} + \frac{\square}{7} + \frac{5}{7} = 3$

7 Rosie, Whitney and Teddy have each been for a walk.

Rosie walked $\frac{5}{8}$ km.

Whitney walked $\frac{7}{8}$ km.

Teddy walked $\frac{3}{8}$ km.

a) How far did they walk altogether? ☐ km

b) Jack also went for a walk.

Altogether the four children walked 3 km.

How far did Jack walk? ☐ km

© White Rose Maths 2019